Exercise 12.1

Q. 1. Draw the letters of English alphabet.

(a) having horizontal line of symmetry. B, C, D, E, I, K

(b) having vertical line of symmetry. A, M, T, U, V, W, Y

(c) having both lines of symmetry. H, O, X

(d) having no line of symmetry. F, G, J, L, P, Q, R, S, N, Z

Q. 2. Draw the lines of symmetry in the following :

(a)

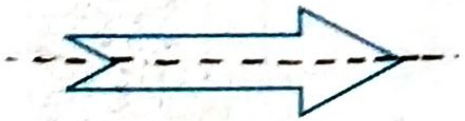

(b)

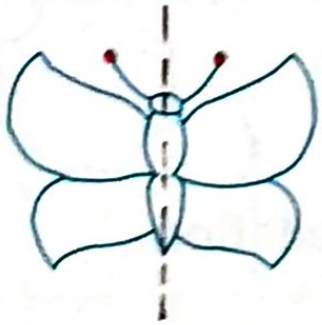

(c)

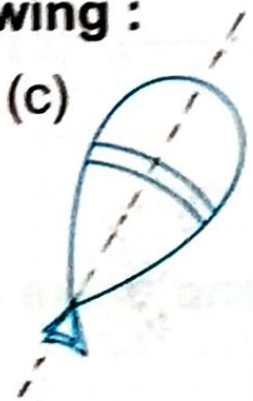

(d)

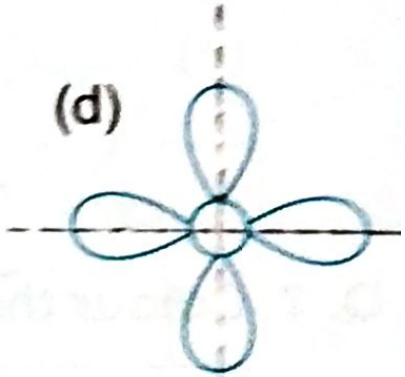

Q. 3.

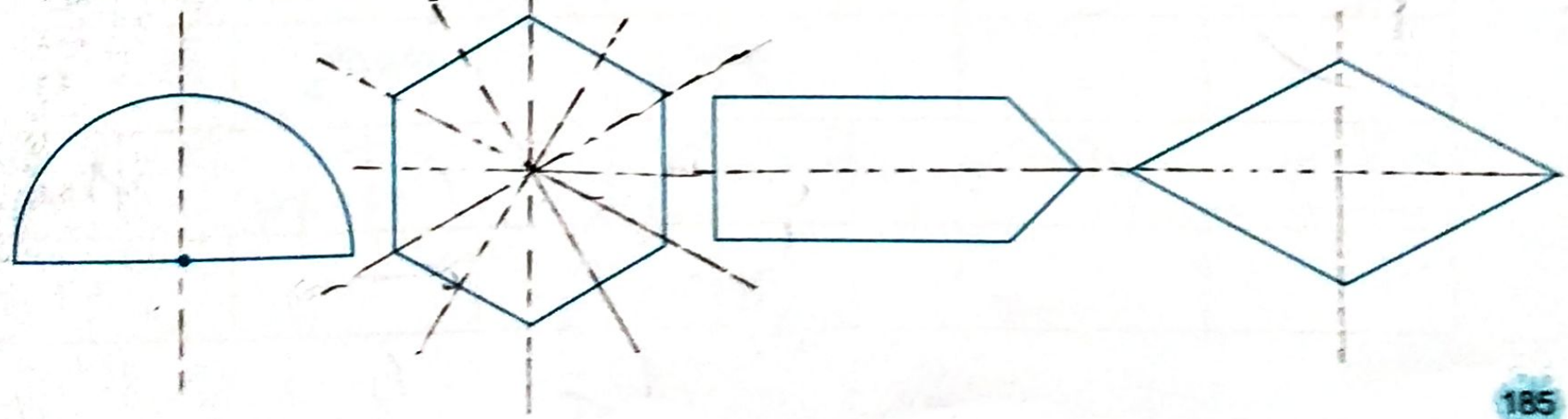

Draw the lines of symmetry in the following :

Q. 4. Complete the following symmetrical shapes.

(a)

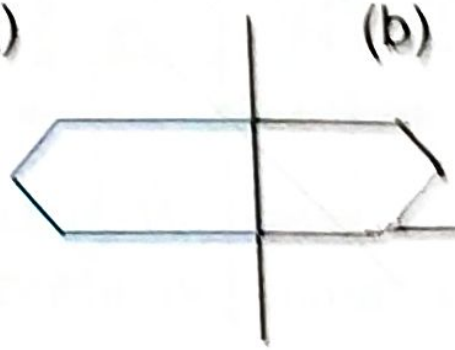

(b)

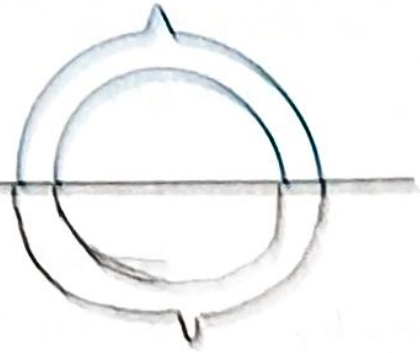

(c)

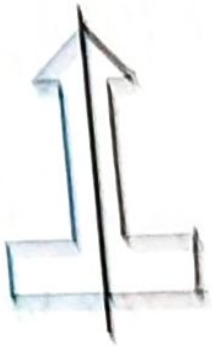

(d)

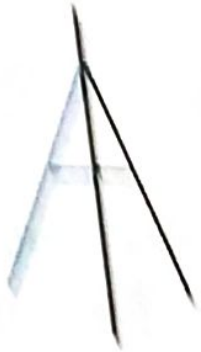